The following figures are multiview drawing of the objects.
Make measurements from the figures and complete the dimensions.

SCALE 1:1

(a)

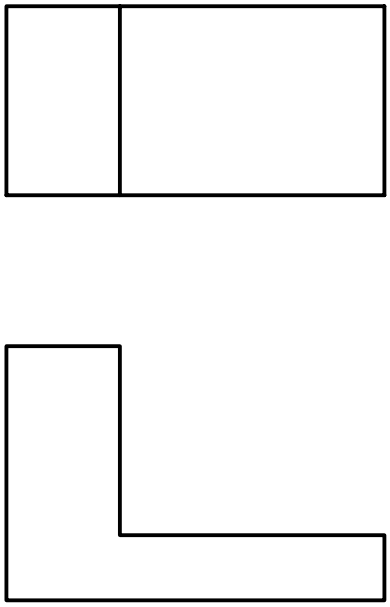

(b)

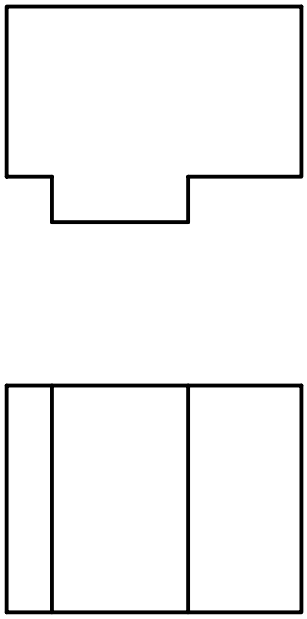

(c)

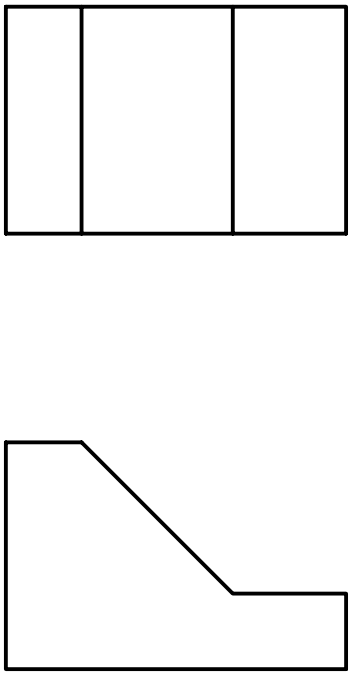

(d)

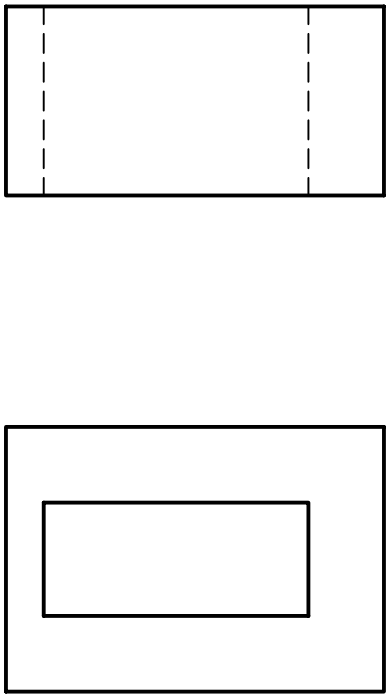